Dirichlet's Principle & Mathematical Logic

Session 2 - Homework Problems

Tutor: Jude Mbroh

Question 1

An ice cream shop offers 10 different flavours of ice cream. You choose a bowl that contains 3 different flavours. How many unique combinations of 3 flavours can you select for the bowl?

Question 2

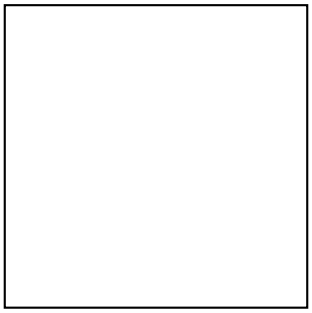

Consider a square with side length 1. Prove that if nine points are placed inside the square, there will always be a set of three points that form a triangle with an area of 1/8 or less.

Question 3

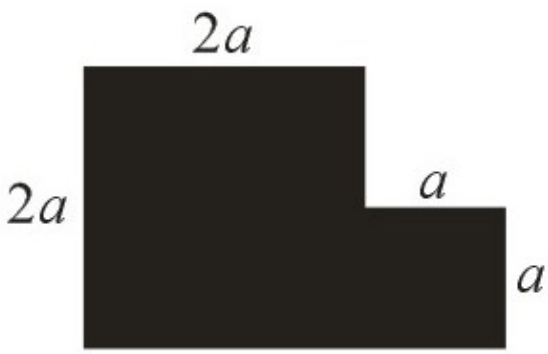

Figure 1: Geometry setup

Cut this figure into three pieces that will fit together to make a square.

Question 4

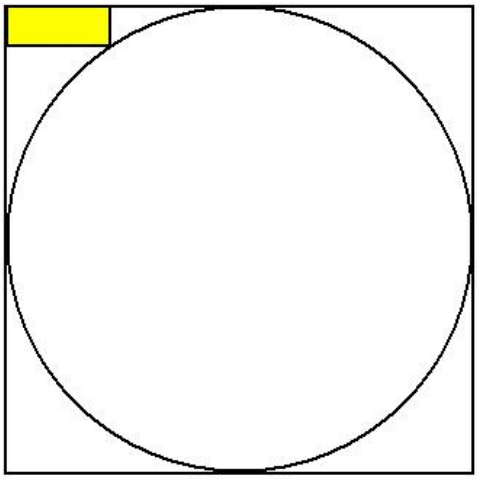

Figure 2: Original Shape

A circle is inscribed in a square, with a rectangle drawn from a corner of the square to a point on the circle, as shown. If this rectangle has side lengths of 6 cm *and 12* cm*, what is the radius of the circle?*